30.3.20 Monday place value year 3

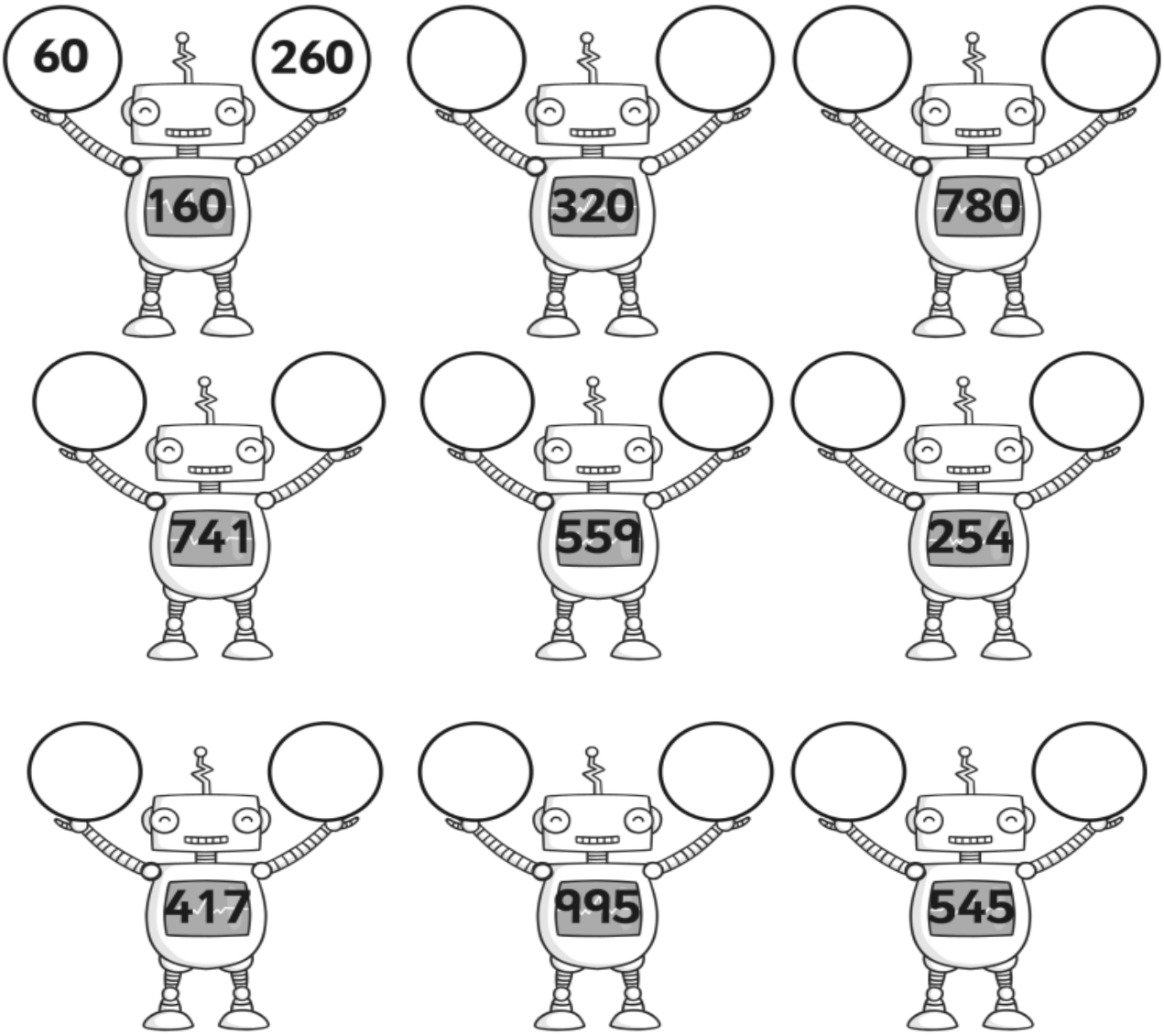

Can you find 100 more than and 100 less than the number in the robot's tummy?

E.g.

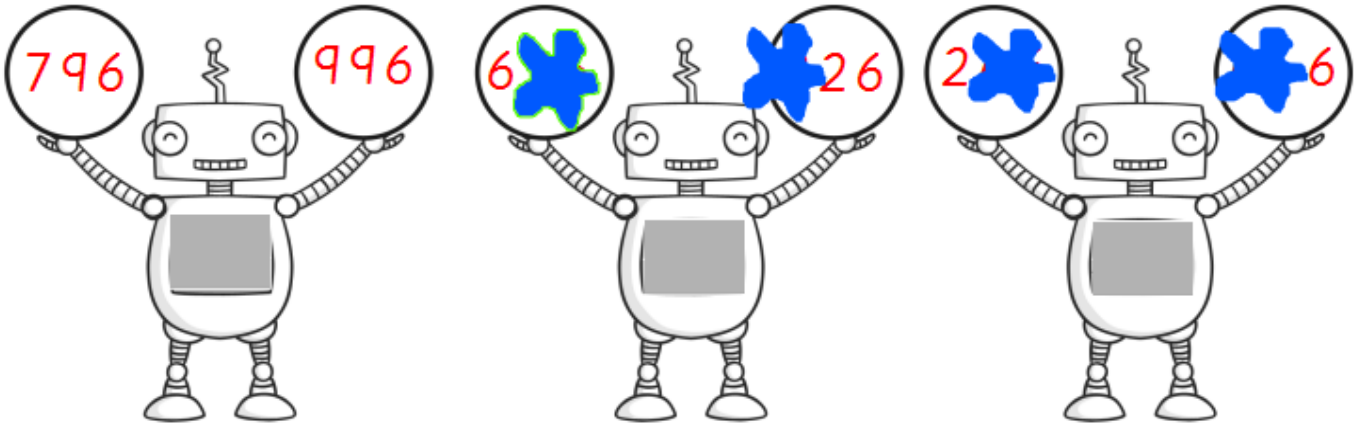

What are the missing numbers on the robots tummys?